Y

Name _____

Balancing Equations [redacted] 2

COMPLETE "*" QUESTIONS LAST - THEY'RE DIFFICULT!!!

1. _____ H_2 + _____ 0_2 → _____ H_20

2. _____ Fe + _____ H_20 → _____ Fe_3O_4 + _____ H_2

3. _____ N_2 + _____ H_2 → _____ NH_3

4. _____ Al_2O_3 → _____ Al + _____ O_2

5. _____ H_2O_2 → _____ H_2O + _____ O_2

* 6. _____ C_2H_6 + _____ O_2 → _____ CO_2 + _____ H_2O

* 7. 2 $C_{10}H_{22}$ + 31 O_2 → 20 CO_2 + 22 H_2O

* 8. _____ Al + _____ S_8 → _____ Al_2S_3

9. _____ $(NH_4)_2Cr_2O_7$ → _____ Cr_2O_3 + _____ N_2 + _____ H_2O

10. _____ $NaHCO_3$ + _____ H_2SO_4 → _____ Na_2SO_4 + _____ H_2O + _____ CO_2

Bonus:

_____ $Ca(OH)_2$ + _____ $(NH_4)_2SO_4$ → _____ $CaSO_4$ + _____ NH_3 + _____ H_2O

_____ KOH + _____ Cl_2 → _____ KCl + _____ KClO + _____ H_2O

KEY - Y

Name _____

Balancing Equations 2 [redacted]

1. 2 H_2 + 1 0_2 → 2 H_20

2. 3 Fe + 4 H_20 → 1 Fe_3O_4 + 4 H_2

3. 1 N_2 + 3 H_2 → 2 NH_3

4. 2 Al_2O_3 → 4 Al + 3 O_2

5. 2 H_2O_2 → 2 H_2O + 1 O_2

* 6. 2 C_2H_6 + 7 O_2 → 4 CO_2 + 6 H_2O

* 7. 2 $C_{10}H_{22}$ + 31 O_2 → 20 CO_2 + 22 H_2O

C = 20
H = 44
O = 62

C = 20
H = 44
O = 62

* 8. 16 Al + 3 S_8 → 8 Al_2S_3

9. 1 $(NH_4)_2Cr_2O_7$ → 1 Cr_2O_3 + 1 N_2 + 4 H_2O

10. 2 $NaHCO_3$ + 1 H_2SO_4 → 1 Na_2SO_4 + 2 H_2O + 2 CO_2

Bonus:

1 $Ca(OH)_2$ + 1 $(NH_4)_2SO_4$ → 1 $CaSO_4$ + 2 NH_3 + 2 H_2O

2 KOH + 1 Cl_2 → 1 KCl + 1 KClO + 1 H_2O